Name: Sample Solution

Email address: _____

CSE 373 Spring 2010: Midterm #1

(closed book, closed notes, NO calculators allowed)

Instructions: Read the directions for each question carefully before answering. We may give partial credit based on the work you **write down**, so if time permits, show your work! Use only the data structures and algorithms we have discussed in class or which were mentioned in the book so far.

Note: For questions where you are drawing pictures, please circle your final answer for any credit.

Good Luck!

Total: 78 points. Time: 50 minutes.

Question	Max Points	Score
1	16	
2	8	
3	14	
4	6	
5	6	
6	10	
7	18	
Total	78	

1. (16 pts) **Big-O**

For each of the functions *f(N)* given below, indicate the tightest bound possible (in other words, giving $O(2^N)$ as the answer to every question is not likely to result in many points). Unless otherwise specified, all logs are base 2. **You MUST choose your answer from the following** (not given in any particular order), each of which could be re-used (could be the answer for more than one of a) – h)):

$O(N^2)$, $O(N^{1/2})O(N^3 \log N)$, $O(N \log N)$, $O(N)$, $O(N^2 \log N)$, $O(N^5)$, $O(2^N)$, $O(N^3)$, $O(\log N)$, $O(1)$, $O(N^4)$, $O(N^{12})O(N^N)$, $O(N^6)$, $O(N^8)$, $O(N^9)$

You do not need to explain your answer.

a) $f(N) = N \cdot (N^2 \log N + N^2)$ $O(N^3 \log N)$

b) $f(N) = \log_{16} (2^N)$ $O(N)$

c) $f(N) = (N/4) \log (N/4) + N/4$ $O(N \log N)$

d) $f(N) = (2N + 2N)^3$ $O(N^3)$

e) $f(N) = N^{1/2} + \log N$ $O(N^{\frac{1}{2}})$

f) $f(N) = N \log (100^3)$ $O(N)$

g) $f(N) = (N \cdot N \cdot N \cdot N)^3$ $O(N^{12})$

h) $f(N) = (N^3 + 2N) / N$ $O(N^2)$

2. (8 pts) **Big-Oh and Run Time Analysis:** Describe the worst case running time of the following pseudocode functions in Big-Oh notation in terms of the variable `n`. ***Showing your work is not required*** (although showing work ***may*** allow some partial credit in the case your answer is wrong – don't spend a lot of time showing your work.). You MUST choose your answer from the following (not given in any particular order), each of which could be re-used (could be the answer for more than one of I. – IV.):

$O(n^2)$, $O(n^3 \log n)$, $O(n \log n)$, $O(n)$, $O(n^2 \log n)$, $O(n^5)$, $O(2^n)$, $O(n^3)$, $O(\log n)$, $O(1)$, $O(n^4)$, $O(n^n)$

I.
```
void silly(int n, int x, int y) {
   if (x < y) {
      for (int i = 0; i < n; ++i)
         for (int j = 0; j < n * i; ++j)
            System.out.println("y = " + y);
   } else {
      System.out.println("x = " + x);
   }
}
```

Runtime: $O(n^3)$

II.
```
int silly(int n, int m) {
   if (n < 1) return n;
   else if (n < 100)
     return silly(n - m, m);
   else
     return silly(n - 1, m);
}
```

$O(n)$

III.
```
void silly(int n) {
   j = 0;
   while (j < n) {
      for (int i = 0; i < n; ++i) {
         System.out.println("j = " + j);
      }
      j = j + 5;
   }
}
```

$O(n^2)$

IV.
```
void silly(int n) {
   for (int i = 0; i < n * n; ++i) {
      for (int j = 0; j < n; ++j) {
         for (int k = 0; k < i; ++k)
            System.out.println("k = " + k);
         for (int m = 0; m < 100; ++m)
            System.out.println("m = " + m);
      }
   }
}
```

$O(n^5)$

3. (14 pts total) **Trees**.

a) (3 pts) What is the minimum and maximum number of nodes *at depth d* in a **full binary tree**? Be sure to list the nodes **at** depth d. Do not include nodes at depth d-1 or d+1 or other depths. (Hint: the root is at depth 0)

Minimum = 2 (if height ≥ 1, otherwise 1)

Maximum = 2^d

b)

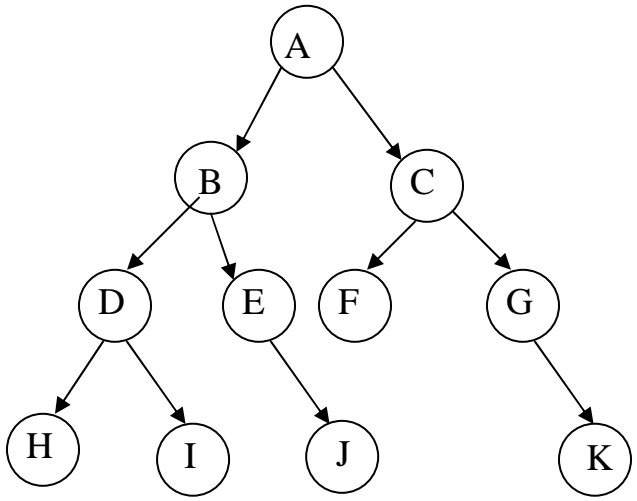

(3 pts) Give traversals of the tree shown at the bottom of this page:

Pre-Order: A B D H I E J C F G K

Post-Order: H I D J E B F K G C A

In-Order: H D I B E J A F C G K

c) (1 pt) What is the height of the tree shown below: 3

d) (1 pt) Is it AVL balanced (ignore the values, only look at the shape): YES / NO

3.

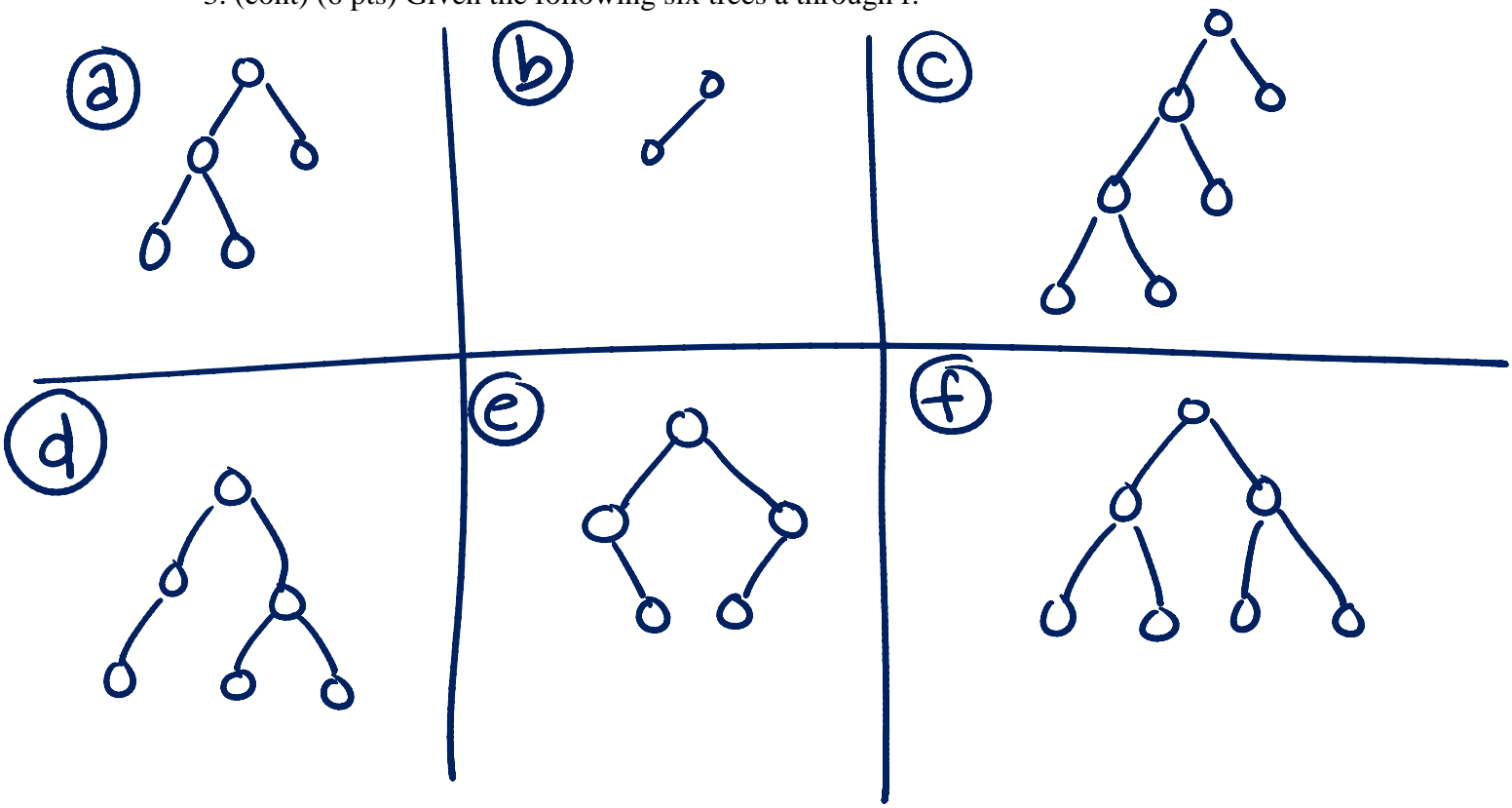

(cont) (6 pts) Given the following six trees a through f:

List the letters of all of the trees that have the following properties: (Note: It is possible that none of the trees above have the given property, it is also possible that some trees have more than one of the following properties.)

Full: a, c, f

Complete: a, b, f

AVL balanced: a, b, d, e, f

4. (6 pts total) **Binary Search Trees & Binary Min Heaps**

a) (3 pts) Given the **binary search tree** shown below. Draw what the tree would look like after deleting the value 7. Use one of the methods for deleting described in class or in the book.

Correction – delete 9!

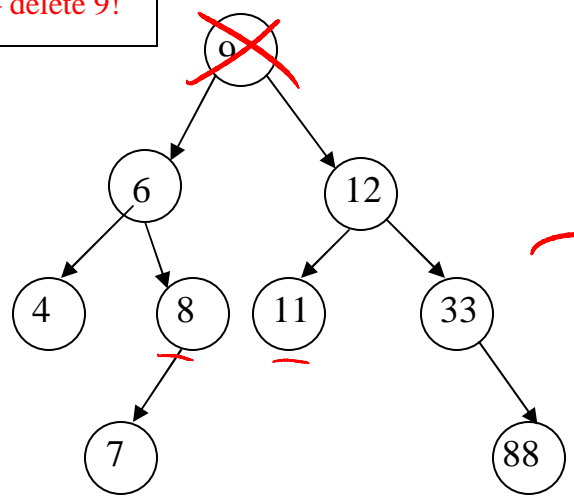

Replace w. successor

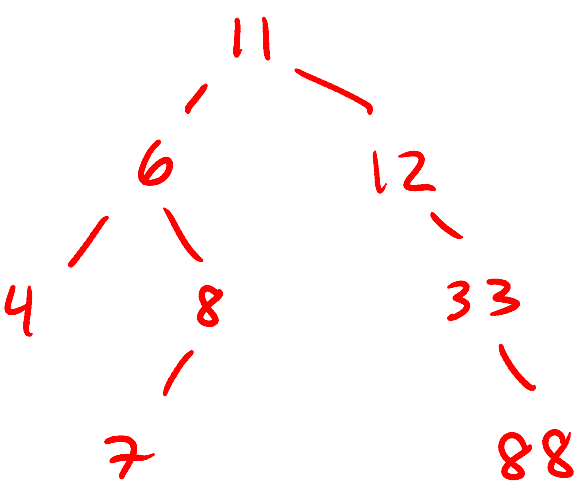

Replace w. Predecessor

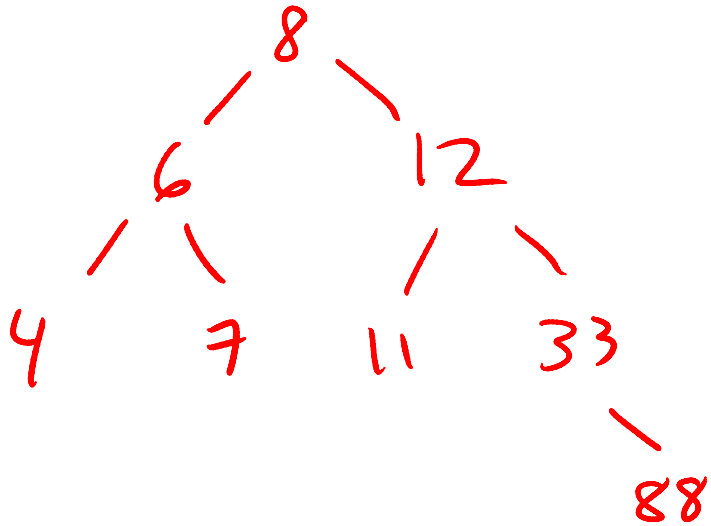

b) (3 pts) You are given a **<u>binary min heap</u>** of height 6. The minimum and maximum number of *comparisons* we might have to do when doing a deletemin is:

Minimum = 2

Maximum = 12

5.

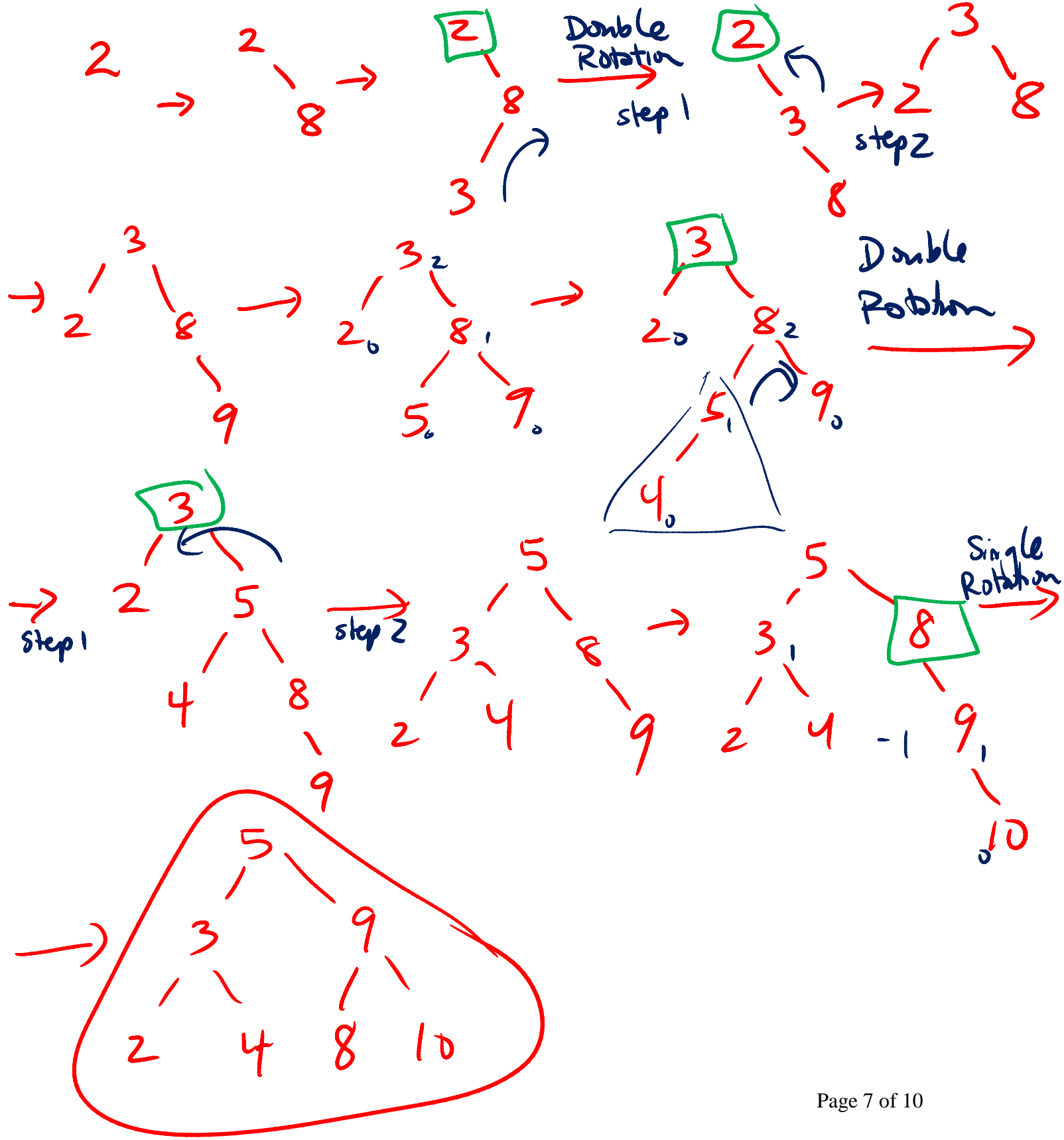

(6 pts) **AVL Trees** Draw the AVL tree that results from <u>inserting the keys: 2, 8, 3, 9, 5, 4, 10 in that order</u> into an <u>initially empty AVL tree</u>. You are only required to show the final tree, although drawing intermediate trees may result in partial credit. If you draw intermediate trees, ***<u>please circle your final tree for ANY credit.</u>***

6. (10 pts total) **Binary Min Heaps**

(a)

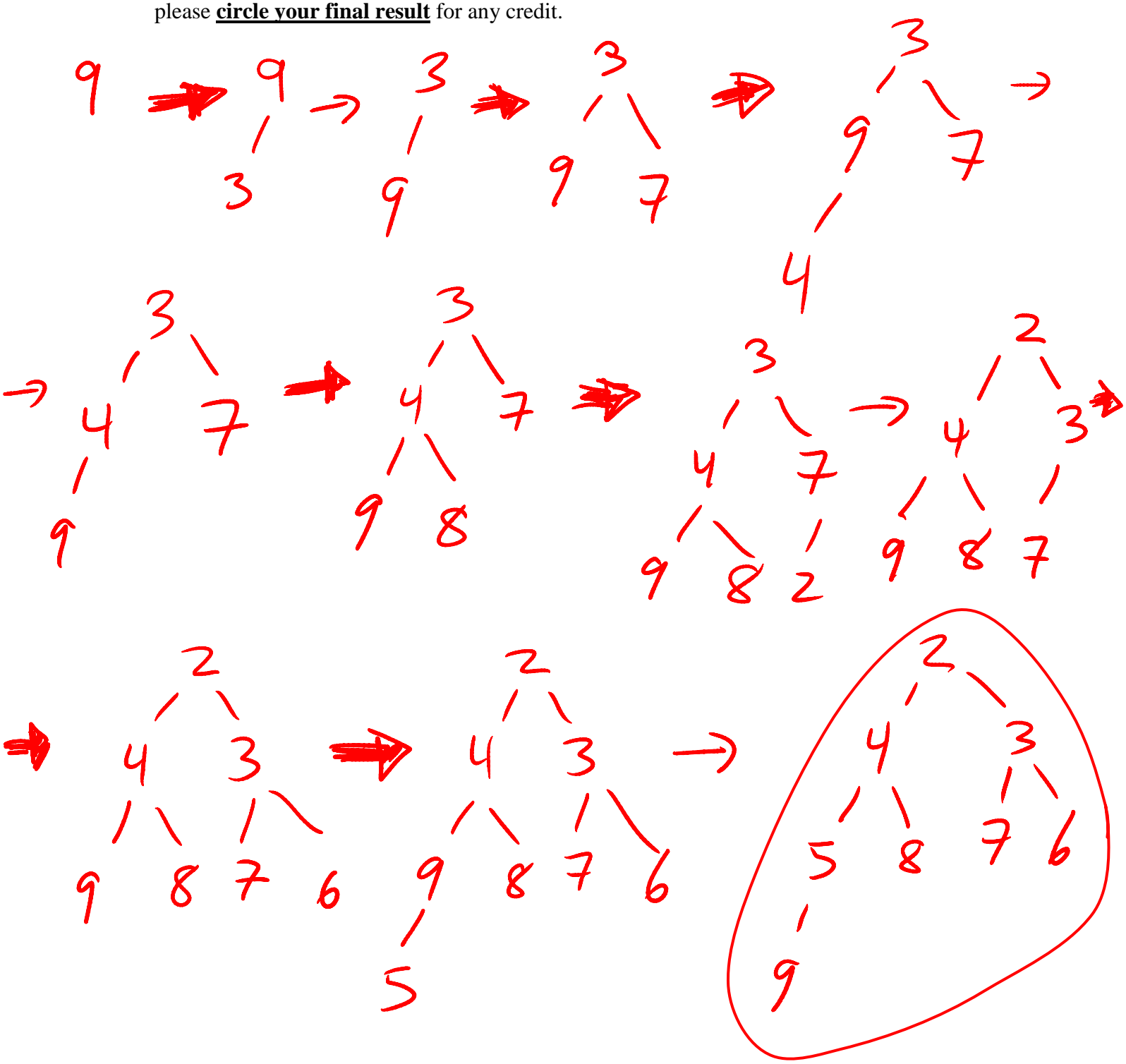

[6 points] Draw the binary min heap that results from inserting ~~9, 3, 7, 4, 8, 2,~~ 6, 5 <u>in that order</u> into an initially empty binary min heap. *You do not need to show the array representation of the heap*. You are only required to show the final tree, although drawing intermediate trees may result in partial credit. If you draw intermediate trees, please **<u>circle your final result</u>** for any credit.

6. **(cont.)**

(b)

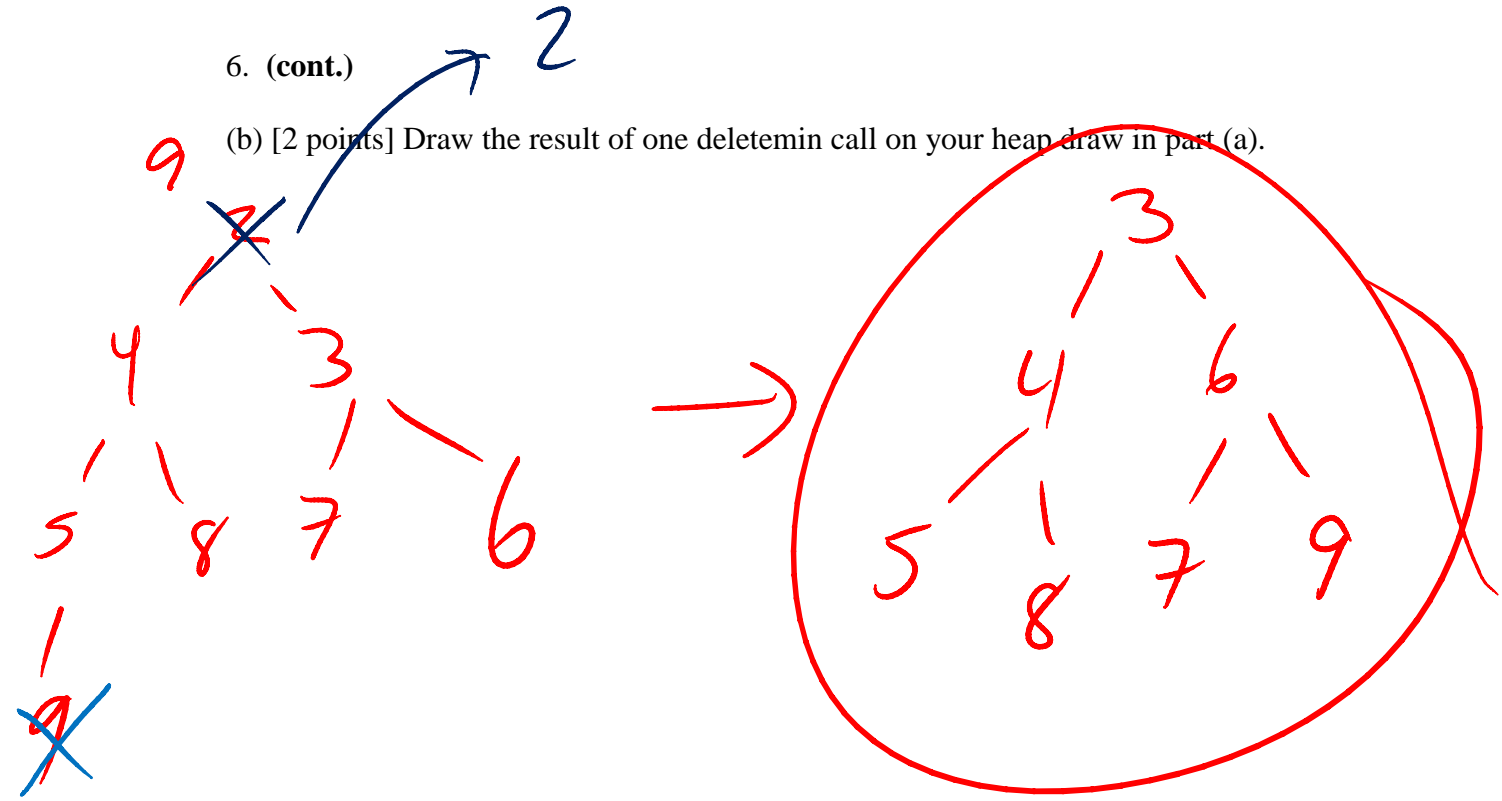

[2 points] Draw the result of one deletemin call on your heap draw in part (a).

(c)

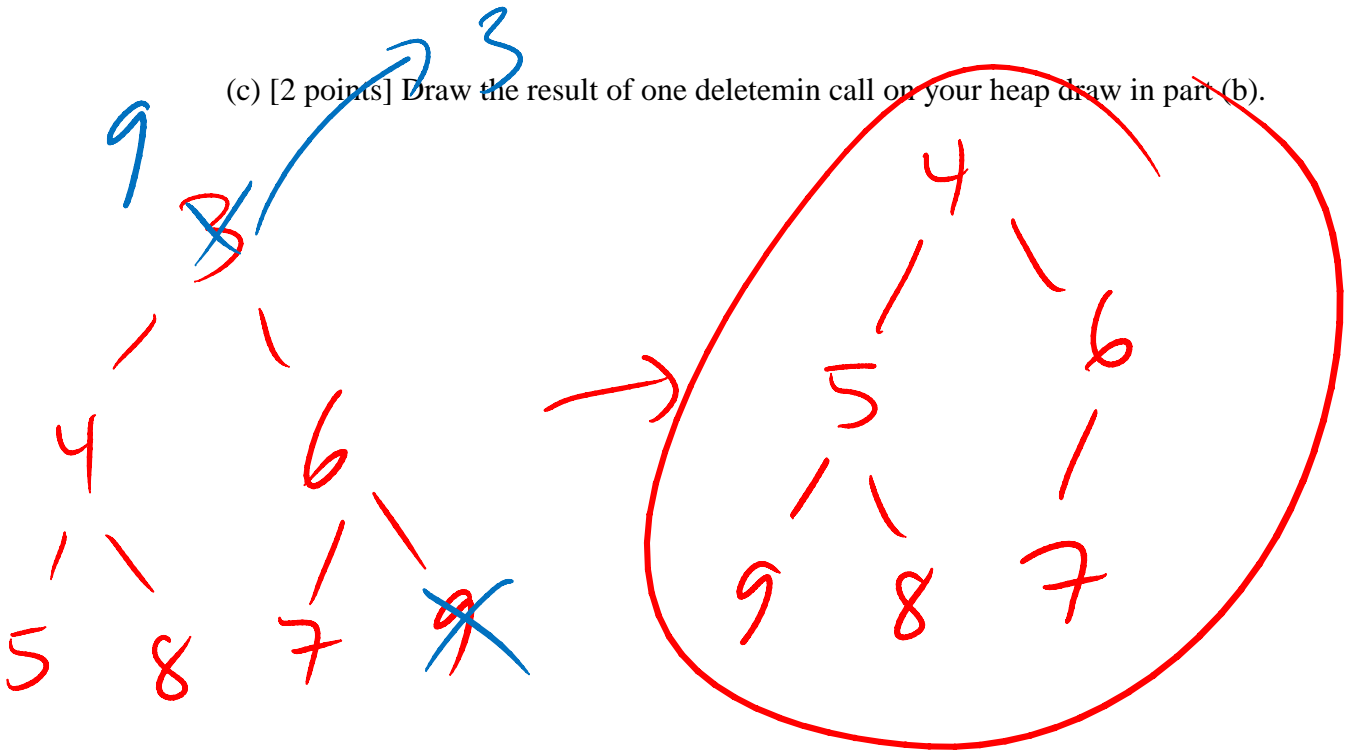

[2 points] Draw the result of one deletemin call on your heap draw in part (b).

7. (18 pts) **Running Time Analysis:** Give the tightest possible upper bound for the ***worst case*** running time for each of the following in terms of *N*. You MUST choose your answer from the following (not given in any particular order), each of which could be re-used (could be the answer for more than one of a) – f)):

$O(N^2)$, $O(N^{1/2})O(N^3 \log N)$, $O(N \log N)$, $O(N)$, $O(N^2 \log N)$, $O(N^5)$, $O(2^N)$, $O(N^3)$, $O(\log N)$, $O(1)$, $O(N^4)$, $O(N^{12})O(N^N)$, $O(N^6)$, $O(N^8)$, $O(N^9)$

****For any credit, you must explain your answer.** *Assume that the most time-efficient implementation is used.* Assume no duplicate values and that you can implement the operation as a member function of the class – with access to the underlying data structure.

a) Pop a value off a stack containing N elements implemented as an array.

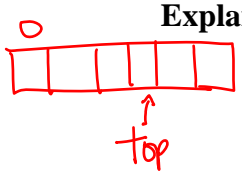

Explanation: Grow stack from index 0 → size-1. So popping just involves returning array[top] + decrementing top. Both are constant time operations.

a) $O(1)$

b) Printing out all the odd values stored in a binary search tree containing N positive integers *in ascending order*. **Explanation:** Do an in-order traversal (O(N)) + for each node, if it's value is odd, print it out. Checking if odd + printing are both constant time operations – do them once per node.

b) $O(N)$

c)

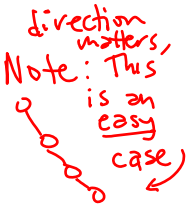

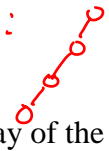

Finding the minimum value in a binary search tree of size N. **Explanation:** To find the minimum, go left until you hit a null ptr. In the worst case, the tree could look like: so you would have to visit all N nodes.

direction matters, Note: This is an easy case

c) $O(N)$

d) Moving the values from a binary min heap, into an initially empty array of the same size. The final contents of the array should be sorted from low to high. **Explanation:** Call deletemin N times. Each call to deletemin gives you the next value (from low to high) + costs O(log N), write it to next empty location in array is constant time. So cost is N ops of cost O(log N) = O(N log N).

d) $O(N \log N)$

e) Finding the *maximum* value in a binary min heap of size N. **Explanation:** The max will be one of the last N/2 values, so you can just search those. But this is still O(N).

e) $O(N)$

f) Printing out the values in an AVL tree in post-order. **Explanation:** A post-order traversal visits each node once regardless of the shape of the tree. So O(N) for AVL tree or regular BST.

f) $O(N)$