Name: _____Sample Solution_____

Email address (UWNetID): _____

CSE 332 Winter 2015: Final Exam

(closed book, closed notes, no calculators)

Instructions: Read the directions for each question carefully before answering. We may give partial credit based on the work you **write down**, so show your work! Use only the data structures and algorithms we have discussed in class so far.

Note: For questions where you are drawing pictures, please circle your final answer.

You have 1 hour and 50 minutes, work quickly and good luck!

Total: Time: 1 hr and 50 minutes.

Question	Max Points	Score
1	10	
2	6	
3	14	
4	10	
5	6	
6	10	
7	19	
8	12	
9	5	
10	8	
Total	100	

Name: _____

1) [10 points total] Sorting: (Assume that array **`sun[]`** has indices: **`0`** to **`size-1`**)

```
SunnySort(int[] sun) {
     for (int i = 1; i < size; i++) {
       int j;
       int temp = sun[i];
       for (j = i; j > 0 && temp < sun[j-1]; j--) {
          sun[j] = sun[j-1];
       }
       sun[j] = temp;
     }
}
```

a) **[2 points]** This is actually a sort mentioned in class. What sort is this? Insertion Sort

b) **[4 points]** Describe the best and worst case data set for this sort. (If all cases behave similarly, please state that.) What is the big-O running time of those two data sets?

Best Case data set? Sorted order

Best Case running time? $O(n)$

Worst Case data set? Reverse Sorted order

Worst Case running time? $O(n^2)$

c) **[2 points]** Is it an **in-place** sort? Why or why not?
(no credit without a reason or a definition of in-place, for partial credit define in-place sorting)

Yes - uses only constant extra space (variable temp)

d) **[2 points]** Is it a **stable** sort? Why or why not?
(no credit without a reason or definition of stable, for partial credit define stable sorting)

Yes - only swaps if value being inserted is less than what is being compared with

Name: _____

2) [6 points total] Multiple Choice & Short Answer

a) **[2 points]** What is the running time of Dijkstra's algorithm (assuming an adjacency list representation, and priority queues are used)?

$O(V \log V + E \log V)$

b) **[2 points]** Given a graph with |V| vertices and |E| edges, what is the <u>space requirement</u> (in big-O) for representing the graph. Pick your answers from the following:

O(|E|), O(|V|), O(|V|^2), O(|E|^2), O(|E| + |V|), O(|E| * |V|), O(|E|^2 + |V|), O(|V|^2 + |E|), O(|V|^2 + |E|^2), O(|V|^2 * |E|^2).

As an adjacency list? $O(V+E)$

As an adjacency matrix? $O(V^2)$

c) **[2 points]** Which of the two graph representations is preferable for a *sparse* graph (in terms of using the smallest amount of space) (choose the best answer)?

Circle **<u>ONE</u>** (and only ONE answer):

i. An adjacency list, but only if there is only one edge for each vertex

ii. An adjacency list, but only if the number of edges is less than |V|

iii. An adjacency list

iv. An adjacency matrix, but only if |V| is large

v. An adjacency matrix, but only if |E| is large

vi. An adjacency matrix.

Name: _____

3)

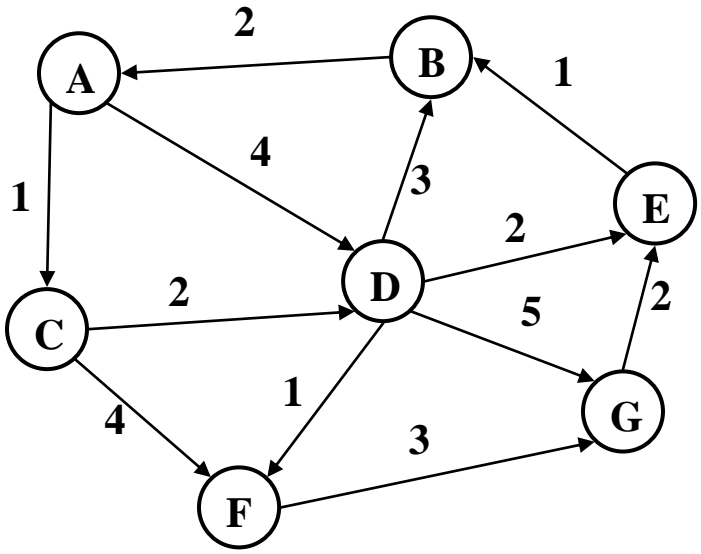

[14 points total] Graphs and Dijkstra's Algorithm
Use the following graph for this problem:

a) **[2 points]** List a valid **topological ordering** of the nodes in the graph above (if there are no valid orderings, state why not).

None Possible, there is a cycle (e.g. ABDA)

b) **[5 points]** Step through Dijkstra's Algorithm to calculate the single source shortest path from A to every other vertex. You **must show your steps** in the table below for full credit. Show your steps by crossing through values that are replaced by a new value. Break ties by choosing the lowest letter first; ex. if B and C were tied, you would explore B first. *Note that the next question asks you to recall what order vertices were declared known.*

Vertex	Known	Distance	Path
A	T	0	
B	T	6	D
C	T	1	A
D	T	~~4~~ 3	~~A~~ C
E	T	5	D
F	T	~~5~~ 4	~~C~~ D
G	T	~~8~~ 7	~~D~~ F

Name: _____

c) [1 point] In what order would Dijkstra's algorithm mark each node as *known*?

A C D F E B G

d) [1 point] List the shortest path from A to G?

A C D F G

e) [2 points] For each modification to the graph on the previous page described below, indicate whether the modification would cause Dijkstra's algorithm to *fail* to find a shortest path when starting at A. That is, *running Dijkstra's would find a shortest path from A to some vertex which was* ***not*** *the actual shortest path to that vertex*. Assume each modification is applied independently to the original graph (they are not all combined).

Circle one for each of i. thru ii.

e.g. ADC cost = 0 vs. AC = 1

i.	Add an edge DC with weight of -4	o.k.	Dijkstra's would fail
ii.	Change weight on edge AC to -2	o.k.	Dijkstra's would fail

f)

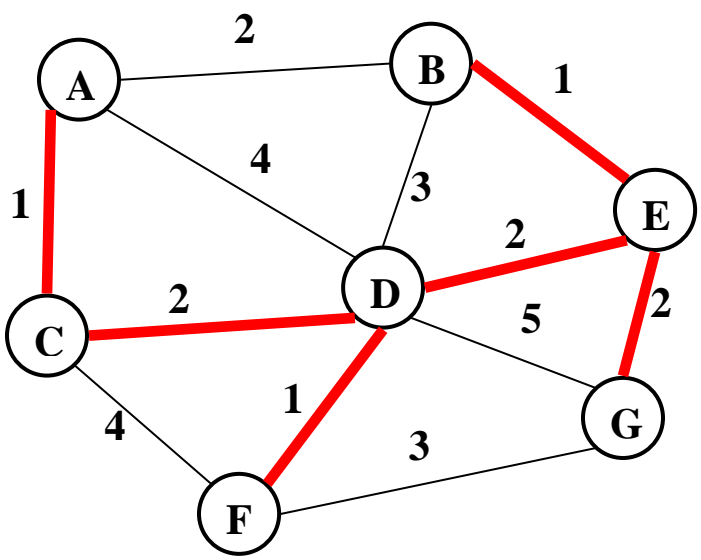

[2 points] Give a Minimum Spanning Tree (MST) of the graph below by highlighting the edges that would be part of the MST.

(can also select AB + leave out one of the other length 2 edges)

g) [1 point] Kruskal's algorithm to find the minimum spanning tree made use of a data structure we only used for Kruskal's called __Disjoint Set or Union/Find _____.

Name: _____

4) **[10 points]** In Java using the ForkJoin Framework, write code to solve the following problem:

- **Input**: An array of ints (does not contain duplicates)
- **Output**: the *maximum* value and *its location* (index) in the Input array.

- Do **not** employ a sequential cut-off: **the base case should process one element**. (You can assume the input array will contain at least one element.)
- Give a class definition, `FindMax`, **along with any other code or classes needed**.
- We have provided some of the code for you, you should also **fill in** the _____ part.

```
import java.util.concurrent.ForkJoinPool;
import java.util.concurrent.RecursiveTask;


class Pair { // You are not required to use this class
      int a;
      int b;
      public Pair (int a, int b) {
            this.a = a;
            this.b = b;
      }
}


class Main{
      static final ForkJoinPool fjPool = new ForkJoinPool();
      ___Pair___ findMax (int[] array) {
        return fjPool.invoke(new FindMax(___0, array.length, array___));
      }
}
```

Please fill in the two "_____" above and write your code on the next page.

4) Continued. Write your code on this page.

```
public class FindMax extends RecursiveTask<Pair> {
   int low;
   int high;
   int[] array;

   public FindMax(int low, int high, int[] array) {
      this.low = lo;
      this.high = hi;
      this.arr = array
   }

   protected Pair compute() {
      if (high - low < 2) {
         return new Pair(low, array[low]);
      } else {
         int mid = (low + high) / 2;
         FindMax left = new FindMax(low, mid, array);
         FindMax right = new FindMax(mid, high, array);
         left.fork();
         Pair rightResult = right.compute();
         Pair leftResult = left.join();
         if (leftResult.b > rightResult.b) {
            return leftResult;
         } else {
            return rightResult;
         }
      }
   }
}
```

Name: _____

5) **[6 points] Speedup**

Given a program where 75% of it is parallelizable (and 25% of it must be run sequentially) what is the maximum ***speedup*** you would expect to get with 5 processors. Note: **<u>You must show your work for any credit</u>**. For full credit give your answer as a number or a simplified fraction (not a formula).

$$\text{Speedup on } P \text{ processors} = \frac{T_1}{T_P} = \frac{1}{S + \left(\frac{1-S}{P}\right)} = \frac{1}{0.25 + \left(\frac{0.75}{5}\right)}$$

$$= \frac{1}{0.25 + 0.15}$$

$$= \frac{1}{0.40} = \frac{10}{4}$$

$$= \frac{5}{2} = 2.5$$

Name: _____

6) **[10 points] Parallel Prefix <u>FindMax</u>:**

a)

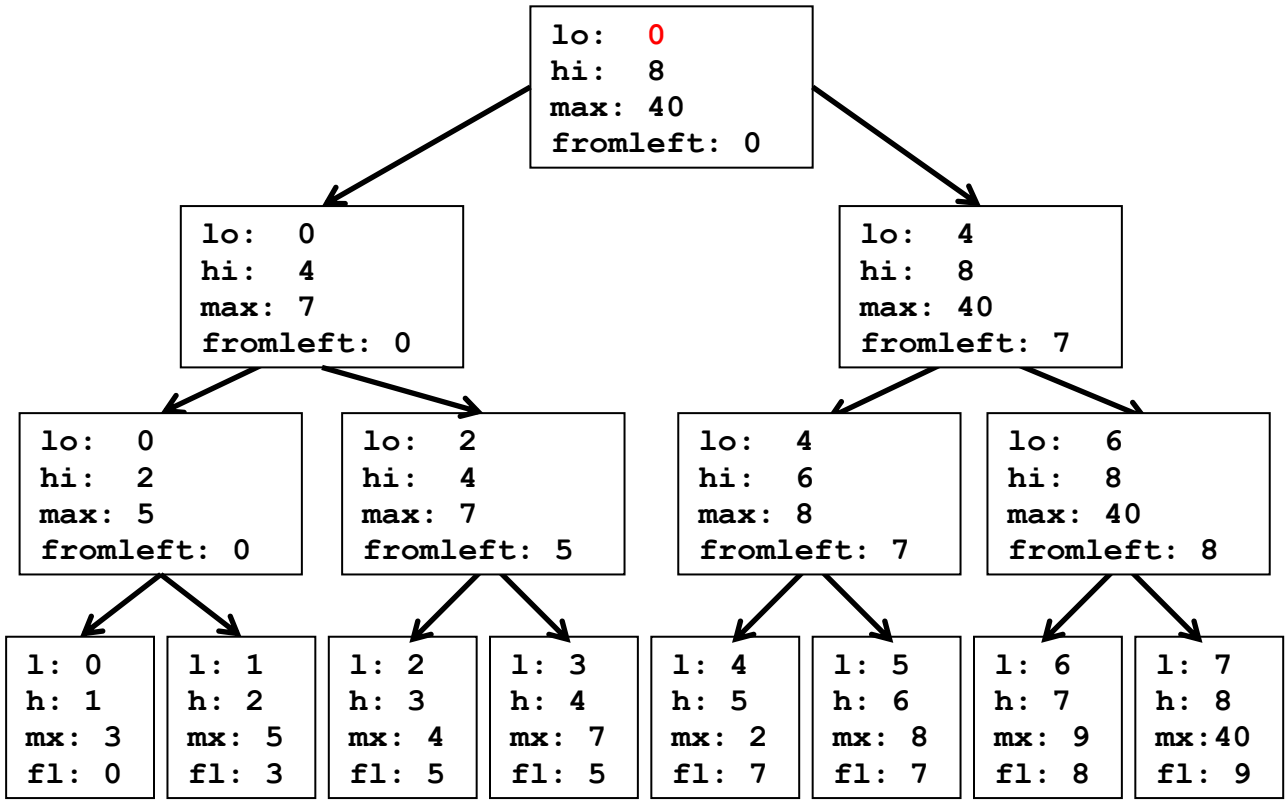

Given the following array as input, perform the parallel prefix algorithm to fill the **output** array with the **<u>maximum</u> value contained in all of the cells to the left** (including the value contained in that cell) in the input array. Fill in the values for: **lo, hi, max,** and **fromLeft** in the tree below. Do not use a sequential cutoff. You can assume that the array contains only positive integers. **Note**: This is findMax, NOT sum!

Index	0	1	2	3	4	5	6	7
Input	3	5	4	7	2	8	9	40
Output	3	5	5	7	7	8	9	40

b) How is the **fromLeft** value computed for a node in the tree? Specifically, if you have a node with **max** & **fromLeft** computed, how do you compute **fromLeft** for its left & right children (both of which have **max** already computed).

Left child's fromLeft:

parent's fromLeft <u>or</u> fromLeft

Right child's fromLeft:

max (parent's fromLeft, sibling's max)

or max(fromLeft, left.max)

Name: _____

7) **[19 points]** The following class implements a dictionary storing (int key, E data) pairs as a "move to front" unsorted linked list. It assumes no duplicate keys will be inserted.

```
public class MoveToFrontList<E> {
      private Node front = null;
      // Remove Node containing key from the list & return data
      // associated with key or null if key not found.
      synchronized E delete(int key){…}
      // Insert (key, data) at the front of the list.
      synchronized void insert(int key, E data){
            front = new Node(key, data, front);
      }
      // Find (key, data) and move to the front of the list.
      // Return data associated with key or null if key not found.
      E findAndMove(int key){
            E tempData = delete(key);
            if (tempData != null) insert(key, tempData);
            return tempData;
      }
```

a) Does the code above have (circle all that apply):

potential for deadlock, a data race, a race condition, none of these

b) If possible, show (using code as done in class) an interleaving of two or more threads where a value that ***is*** in the list would not be found. If not possible, explain why not.

findAndMove (a) { ← finds a

tempData ⇐ a's Data //deletes a → Doesn't find a!

findAndMove (a) {

tempData = null; a not there!

return null;

}

insert (a, tempData)

return tempData

}

c) *If we change the* `findAndMove` *method to be* **`synchronized`**, now, does the code above have (circle all that apply) (Note: **`synchronized`** uses re-entrant locks):

potential for deadlock, a data race, a race condition, none of these

d) Say we added another `find` method to this class that only finds values, but does not move them (does not modify the list). (See the code for `find` on the next page.) If *all other methods* are **`synchronized`**, but our new `find` method is <u>not</u> **`synchronized`**, does the code above plus this new `find` method have (circle all that apply):

potential for deadlock, a data race, a race condition, none of these

find reads front while someone else could be writing it

e) Say that *instead* of using **`synchronized`** **at all**, we used a readers/writer lock on the list. Modify the code below to use a `RWLock`. **Draw arrows and label them to show where you are locking and unlocking (be <u>very exact</u> with your arrows).** Use any reasonable names for the `RWLock` methods you use. You can assume that `RWLock` is re-entrant. (<u>You can ignore the `delete` method itself</u> – assume it "does the right thing".)

```
public class MoveToFrontList<E> {
      private RWLock lk = new RWLock();
      private Node front = null;
      // Remove Node containing key from the list & return data
      // associated with key or null if key not found.
      E delete(int key){…}
      // Insert (key, data) at the front of the list.
      void insert(int key, E data){          lk.acquire_write();
            front = new Node(key, data, front);   lk.release_write();
      }
      // Find (key, data) and move to the front of the list.
      // Return data associated with key or null if key not found.
      E findAndMove(int key){   lk.acquire_write(),   to prevent bad interleavings
            E tempData = delete(key);
            if (tempData != null) insert(key, tempData);
            return tempData;   lk release_write(),
      }
      // Find (key, data) but does NOT move it.
      // Return data associated with key or null if key not found.
      E find(int key, E data){   lk.acquire_read();
            Node temp = front;
            while (temp != null) {   lk.release_read(),
                  if (temp.key == key) return temp.data;
                  temp = temp.next;
            }   lk.release_read(),
            return temp;
      }
}
```

f) Would you expect using a single readers/writer lock as shown above to have better or worse or the same performance as using **`synchronized`** on ***<u>all</u>*** methods? **Explain** – be specific.

Better – Could have multiple <u>finds</u> in parallel

g) What if instead of using a single readers/writer lock on the whole list as shown above, you used a readers/writer lock on every *individual node*. We will require that all operations lock every node they touch in the list until they are done with their operation. `delete`, `insert`, and `findAndMove`, will lock all nodes in their path for writing, while `find` will lock all nodes in its path for reading. Would you expect this to have better or worse or the same performance as a single lock? **Explain** why – be specific.

Worse or Same → no more concurrency (but more locking + unlocking) (all must lock the front)

Name: _____

8) **[12 points] Sorting**

a) **Radix Sort:** Give a formula for the worst case big-O running time of radix sort. For full credit, your formula should include all of these variables:

max_value – the values to be sorted range from 0 to max_value
radix – the radix or base to be used in the sort
n – the number of values to be sorted

Answer:
$O(\log_{radix} max\_value \cdot (n + radix))$

b) **Quicksort**: Give the ***recurrence*** for each of the following: (Note: We are NOT asking for the closed form.)

Quicksort (parallel sort & parallel partition) – best case span

Answer:
$T(n) = O(\log n) + T(\frac{n}{2})$

Quicksort (parallel sort & parallel partition) – worst case span

Answer:
$T(n) = O(\log n) + T(n-1)$

c) Give big-O runtimes of the following in terms of n. For parallel sorts, give the span.

$O(n \log n)$ Mergesort (sequential) – worst case

$O(\log^2 n)$ Quicksort (parallel sort & parallel partition) – best case span

$O(n \log n)$ Quicksort (parallel sort & parallel partition) – worst case span

$O(n \log n)$ Quicksort (sequential) – best case

$O(n^2)$ Quicksort (sequential) – worst case

9) **[5 points] Amortized**

a) An **Insert** operation on a Binary Search Tree (BST) has the following running times (give your answer in big-O, N is number of items in the BST):

Worst case running time ____O(N)_____

Average case running time ____O(log N)_____

Amortized running time ____O(N)_____

b) Your brilliant TAs have come up with a new dictionary called a CSE332-Tree that has the following characteristics: Worst case running time for a **find** operation is O(N), Amortized running time for a **find** operation is O(1). Running times for insert and delete are the same as for AVL trees.

You and your partner are implementing an application that does a lot of **find** operations. Your partner thinks you should use an AVL tree for your application. Considering only the runtime of **find** operations, give an argument for why you should use a CSE332-Tree *instead of an AVL tree*?

If our application can tolerate having an occasional find that takes O(N), and since our application does a lot of find operations, basing our choice on the amortized running time makes sense. We know that with a CSE332-Tree a sequence of M finds would take about O(M) time. This would be better than the O(M * log N) time that we would expect a sequence of AVL operations to take.

Considering only the runtime of **find** operations, describe a situation where you should use an AVL tree instead of a CSE332-Tree.

If your application cannot tolerate an occasional find operation that takes time O(N), then we should pick AVL trees whose worst case time is O(log N).

10) **[8 points] P, NP, NP-Complete**

a) "NP" stands for _____Nondeterministic Polynomial_____

b) What does it mean for a problem to be in NP?

Given a candidate solution, we can verify whether the solution is correct in polynomial time.

c) Give two examples of NP-Complete problems:

_____Hamiltonian Circuit_____ and _____Traveling Salesman _____

d) What should you do if you determine the problem you are trying to solve is NP-complete, yet you still need to solve it?

Use an approximation algorithm that guarantees something close to optimal or a heuristic that seems to work well most of the time. You may also be able to recognize that your problem is actually more restricted than you first thought (e.g. a graph is always a tree) and find an optimal solution in reasonable time for that case.